WORKSHEET C5/1

1.

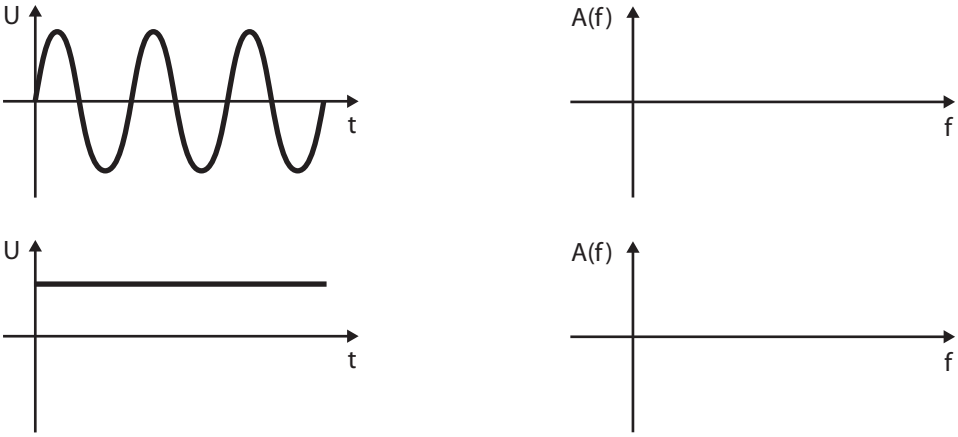

Draw the correct frequency spectrum of attached signals.

2.

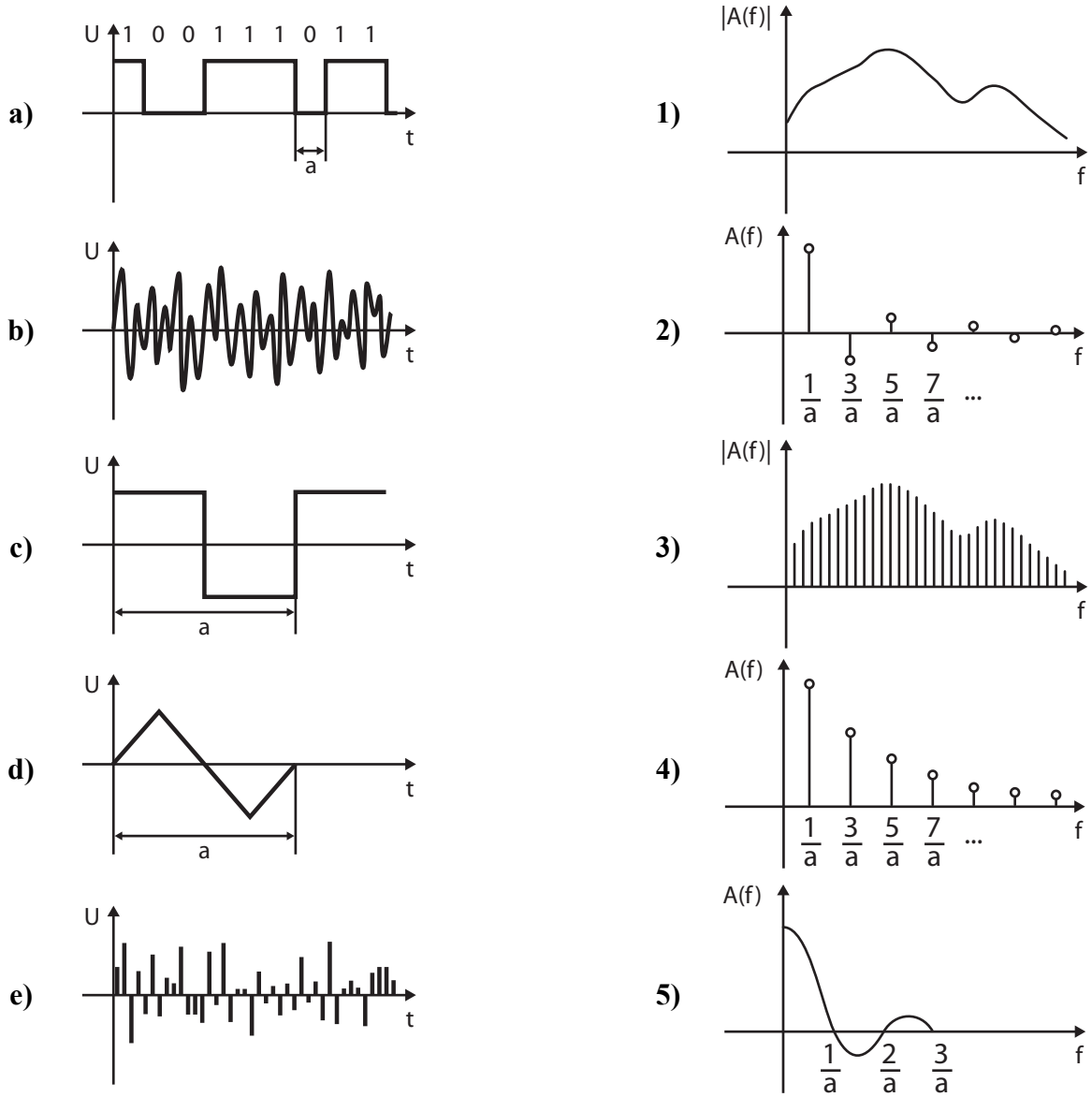

Assign the corresponding frequency spectrum for each signal in time domain.

Lifelong Learning Programme

This project has been funded with support from the European Commission.
This publication [communication] reflects the views only of the author, and the Commission cannot be held responsible for any use which may be made of the information contained therein.

3.

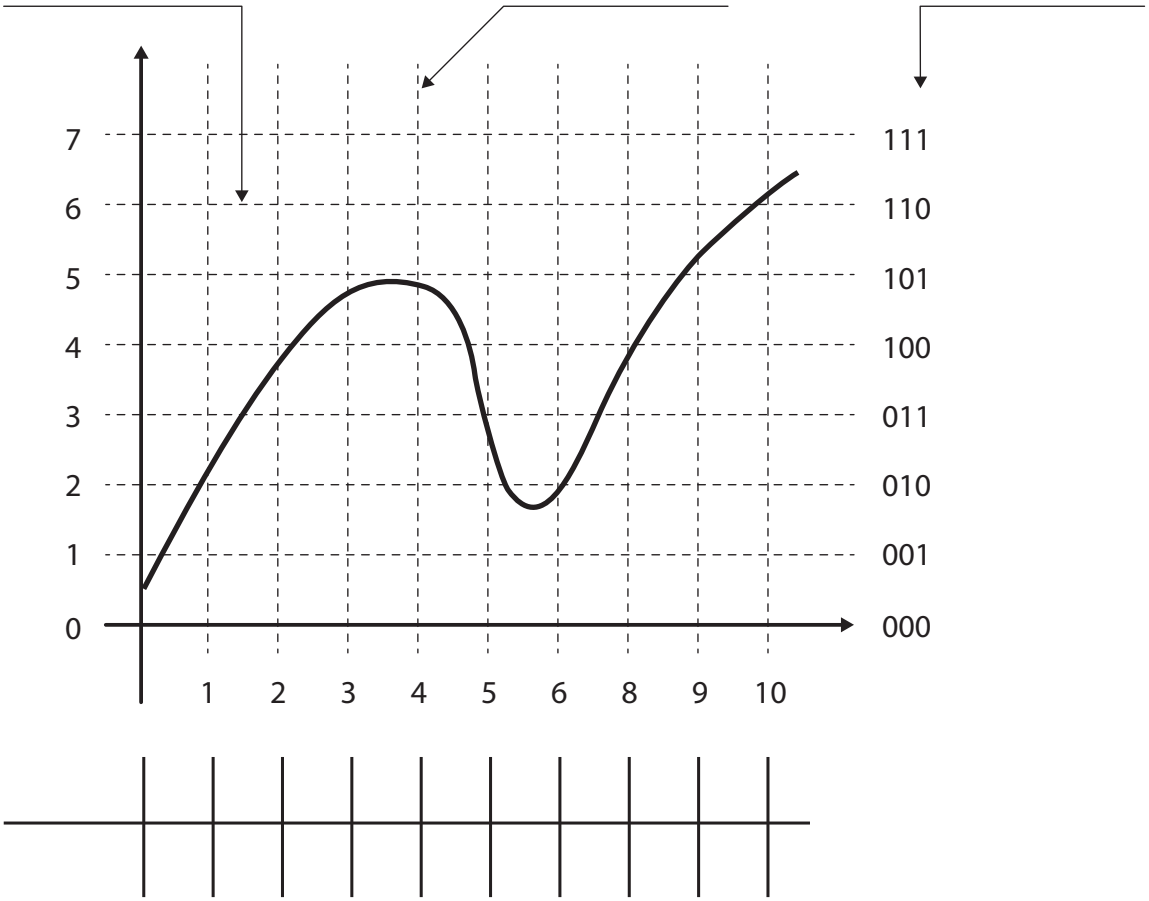

Fill the next image with key operations used for the analog signal processing and describe relevant axis. Further complete the table in relation to the shown signal.

4. **Determine the correct sequence of operations (1 – first, 2 – second, 3 – last).**

____ quantization

____ coding

____ sampling

Lifelong Learning Programme

This project has been funded with support from the European Commission.
This publication [communication] reflects the views only of the author, and the Commission cannot be held responsible for any use which may be made of the information contained therein.